How many cubes long is….

A pencil 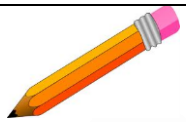	cubes
A felt tip pen 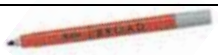	cubes
A maths book 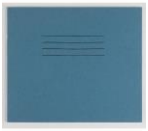	cubes
A water bottle 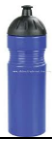	cubes
A ruler 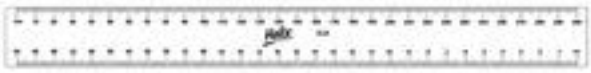	cubes
A table 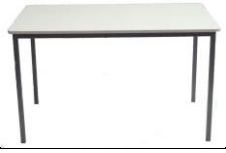	cubes
A chair 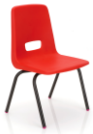	cubes
A lunch box 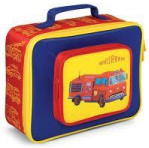	cubes
	cubes
	cubes